Reading a Bar Graph

Name:

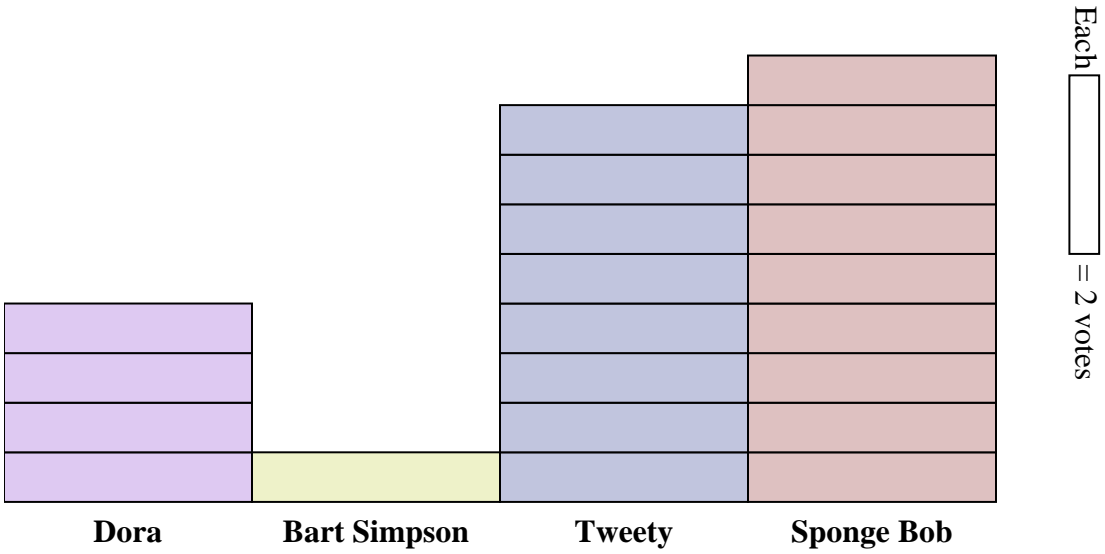

A toy company asked its customers which cartoon character was their favorite. They recorded the results in the bar graph below. Use their graph to answer the questions.

1) How many more people liked Dora than liked Bart Simpson?

2) Which character did the largest number of people say was their favorite?

3) Which character did the fewest number of people say was their favorite?

4) How many people total answered the poll?

5) Did fewer people like Sponge Bob or Dora?

6) Did more people like Dora or Tweety?

7) Which character did exactly 2 people say was their favorite?

8) How many people liked Sponge Bob the best?

9) What is the combined number of people who liked Bart Simpson and Tweety?

10) What is the difference in the number of people who liked Sponge Bob and the number who liked Bart Simpson?

Answers

1. _____
2. _____
3. _____
4. _____
5. _____
6. _____
7. _____
8. _____
9. _____
10. _____

Reading a Bar Graph

Name: **Answer Key**

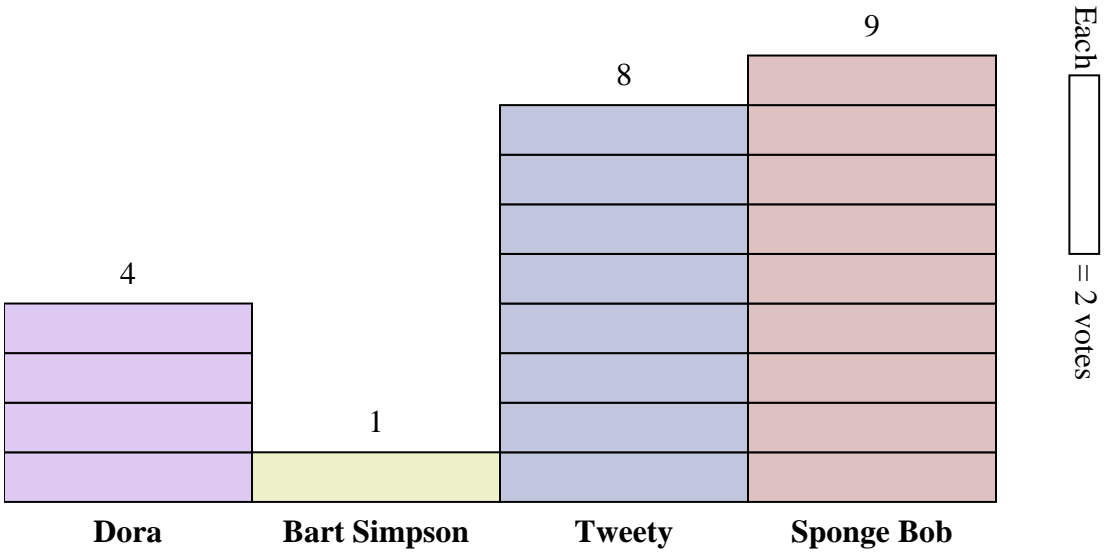

A toy company asked its customers which cartoon character was their favorite. They recorded the results in the bar graph below. Use their graph to answer the questions.

1) How many more people liked Dora than liked Bart Simpson?

2) Which character did the largest number of people say was their favorite?

3) Which character did the fewest number of people say was their favorite?

4) How many people total answered the poll?

5) Did fewer people like Sponge Bob or Dora?

6) Did more people like Dora or Tweety?

7) Which character did exactly 2 people say was their favorite?

8) How many people liked Sponge Bob the best?

9) What is the combined number of people who liked Bart Simpson and Tweety?

10) What is the difference in the number of people who liked Sponge Bob and the number who liked Bart Simpson?

Answers

1. **6**
2. **Sponge Bob**
3. **Bart Simpson**
4. **44**
5. **Dora**
6. **Tweety**
7. **Bart Simpson**
8. **18**
9. **18**
10. **16**